SEEMAX International School

vision upto max limit (Umbrella Oganisation-Om Sarla Babu Educational Trust)

SUMMER HOLIDAY HOMEWORK

2023-24

Class- III

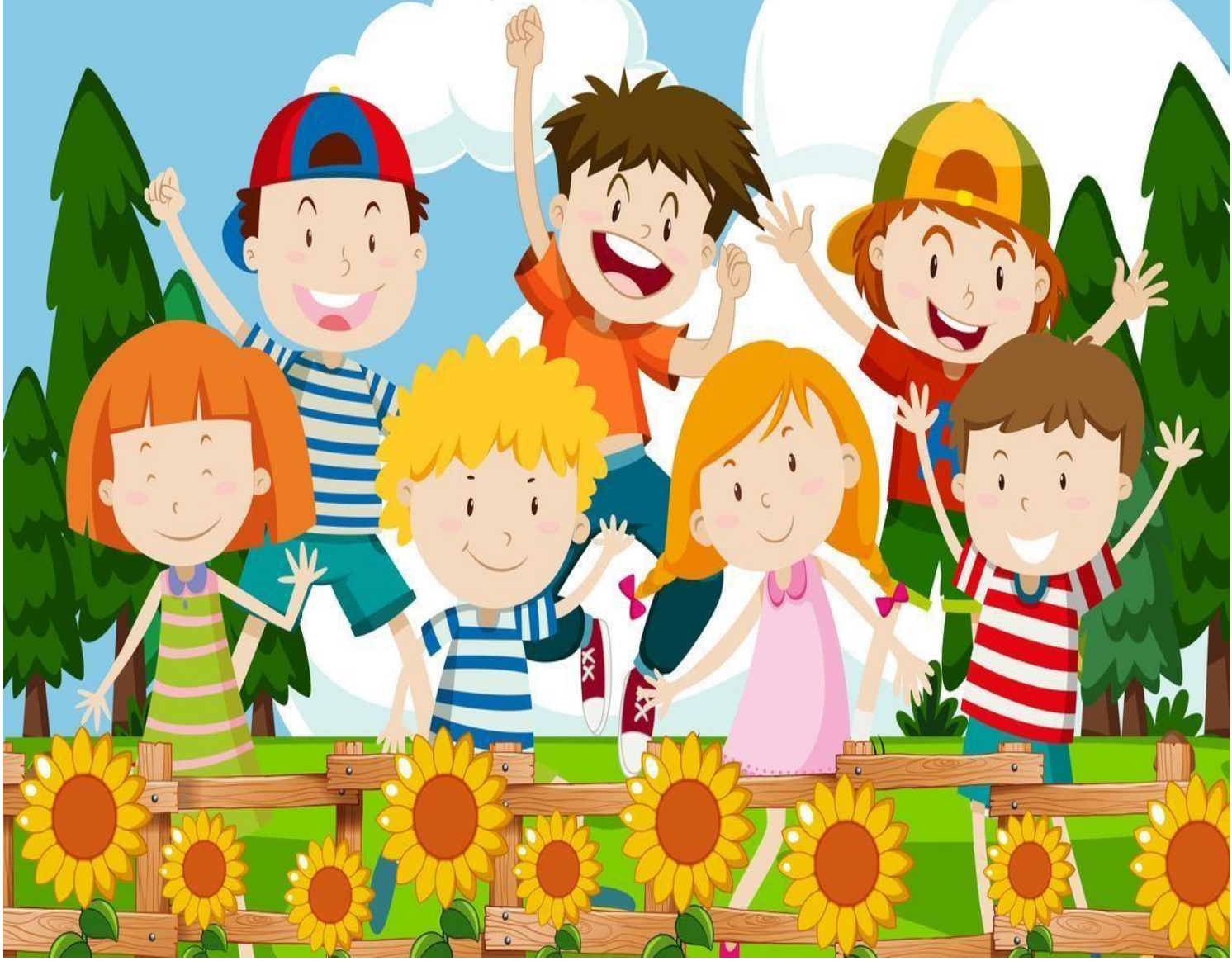

NAME _____

DEAR PARENTS,

GREEN GREETINGS!

"DESPITETHEHOTSUN,WECANSTILLHAVEA

LOTOF FUN, SO VACATION IS HERE

FOR A SWEET RETREAT". SUMMER HOLIDAYS

ARE ROUND THE CORNER AND HERE WE ARE

WITH SOME FRUITFUL ACTIVITIES DESIGNED

AT SEEMAX INTERNATIONAL SCHOOL TO ENHANCE

CHILDREN'S CREATIVITY

AND INNOVATION FOR PROGRESSIVE

LEARNING.

HYGIENE:-

****Brush your teeth twice a day.***

****Do trims your nails often.***

****Do not waste water and electricity.***

****Keep your surrounding and environment clean. It is a bad habit to throw things out of the window, car or a balcony.***

****Make friends having good habits who respect their elders and use good language.***

CLASS-III
SUBJECT:
ENGLISH

Q1) Read the passage and answer the questions that follow.

Ten minutes later I undid my seat straps, pushed gently on the sides of my seat, bent my knees and floated slowly backwards out of my seat. I sat on the ceiling of my cabin and smiled down at Mary.

Mary also undid her straps and pushed the seat. But she pushed too hard and shot up to the ceiling. Helen and I had to catch her.

I really love floating in space. We know people on the earth were watching us and we tried to put on a really good show. We probably looked like three people swimming under water.

Then we strapped ourselves into our seats and had our first meal. That's a difficult thing, too. If you don't spear the food properly with a fork, it floats away all over the place. Most of Mary's food floated away. We had to chase it round the cabin. The TV audience loved that.

1. Why were the women floating and not walking?

_____

2. Where did the writer sit?

_____

3. Why did the three astronauts put up a really good show?

_____

4. What did they pierce their food with?

_____

5. What did the TV audience love? Why do you think they enjoyed it?

_____

_____

_____

Q2)

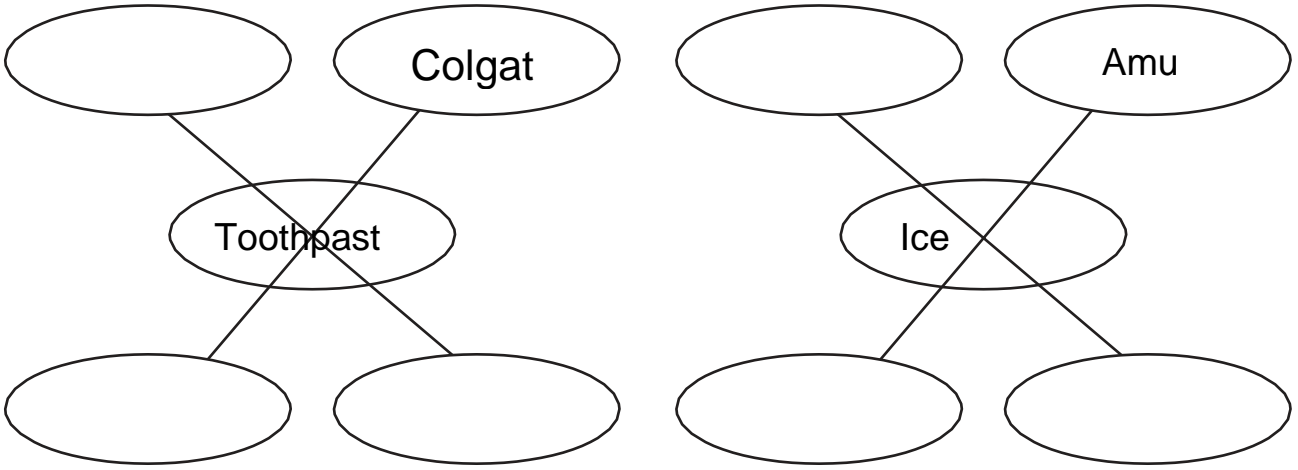

Write proper nouns (special names) for the following common nouns.

Q3) Rewrite the following sentences changing the gender of the underlined nouns.

1. The bridegroom was a young man.

   _____

2. My sister knows your husband.

   _____

3. My uncle is a good host.

   _____

4. This girl is my niece.

   _____

5. The headmaster advised the boys to work hard.

   _____

Q4) Circle the odd one out.

1.	sty	den	nurse	nest	hive
2.	steel	wood	iron	brass	book
3.	teacher	library	doctor	patient	lawyer
4.	Yamuna	coffee	Thames	Nile	Narmada
5.	calf	puppy	dog	kitten	cub

Q5) Write the common nouns for these groups of proper nouns.

1. New York, Delhi, NAGPUR

   _____

2. India, China, Pakistan

   _____

3. BPL, Videocon, Sony

   _____

4. Mahabharta , Bible , Bhagwat Geeta

   _____

5. Rajiv Gandhi, NarendraModi

   _____

Q6) Write a short paragraph in about 40-50 words on "A Visit to Zoo". Use these Value points to write the paragraph.

- How did you get the chance for this trip?
- What preparations did you do for this trip?
- What all did you see in the zoo?
- What did you enjoy the most there?
- What all activities did you do there?
- Why are animals important for us?

Ans-

_____

_____

_____

_____

_____

_____

_____

_____

Q7) Write summary of the lesson 1 from FRAMES –Book in about 40-50 words.
Ans-

ACTIVITIES

ACTIVITY I-Make two book marks mentioning Gender List (25 Words – Masculine to Feminine Gender) & Number List (25 Words –Singular to Plural Noun). Decorate the book marks with beautiful designs.

Activity II-Make a colorful flower and mention important points to keep your safe during Covid-19 on its petals.

Apart from the holiday homework STUDEnts are advised to:

- **Practice**
  English-cursive handwriting-two pages every day.

हिंदी

नाम..... कक्षा – 3

,,,

प्रश्न 2–

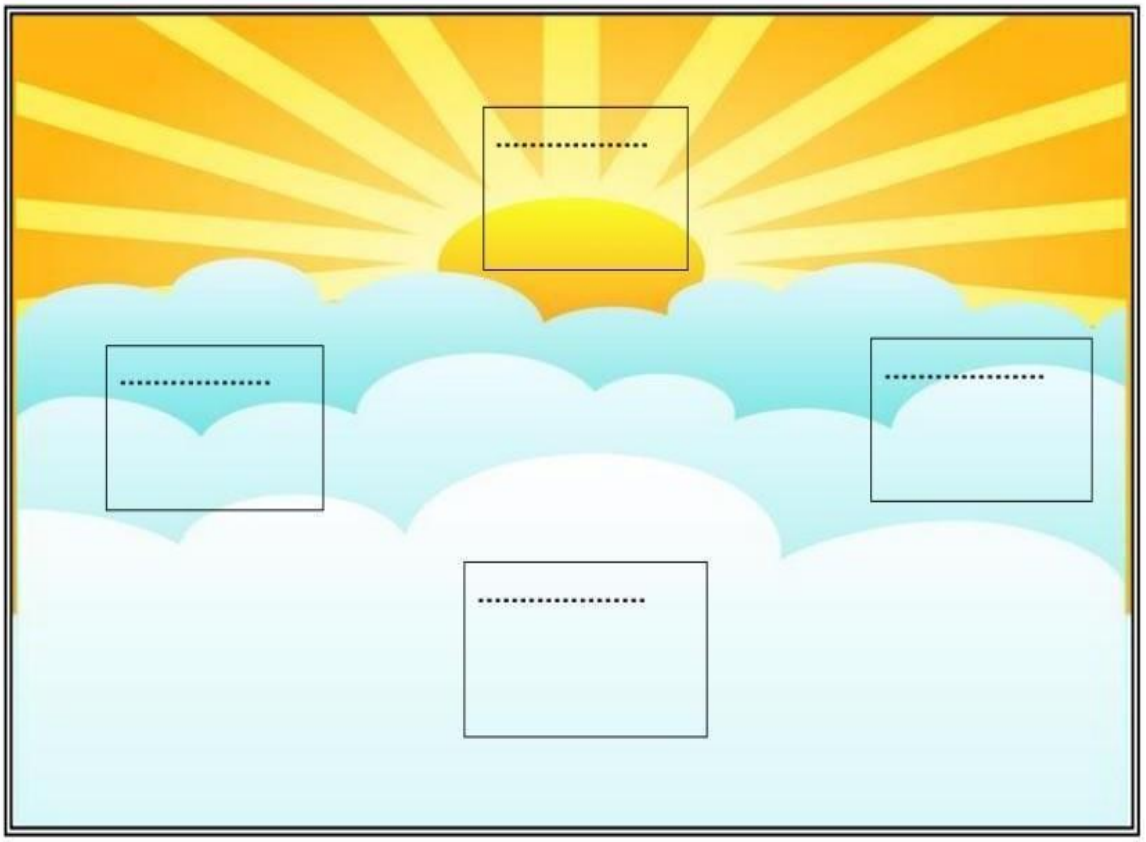

दिशाओं के नाम लिखो –

(क) सूर्य ..... से निकलता है और .....

में डूबता है।

(ख) हिमालय भारत के ..... में है।

(ग) कन्याकुमारी भारत के ..... में है।

प्रश्न 3– हिन्दी के समाचार–पत्र और पत्रिकाएँ पढ़ो। किन्हीं दो के नाम लिखो।

समाचार–पत्र	पत्रिकाएँ
_____	_____
_____	_____

प्रश्न 4–

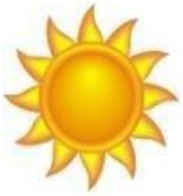

चित्र पहचानकर उनके दो–दो पर्यायवाची लिखिए –

.....

.....

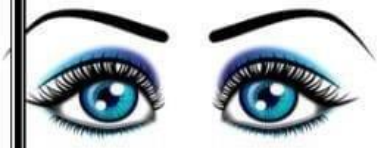

.....

.....

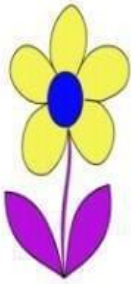

.....

.....

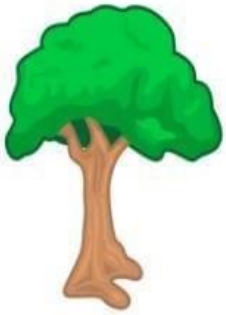

.....

.....

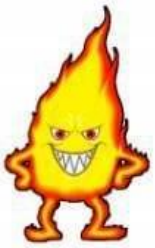

.....

.....

दिन , महीने और साल

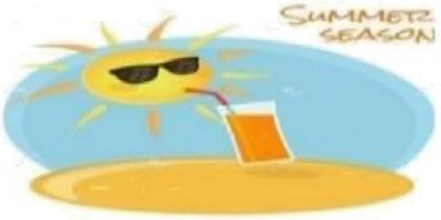

(क) रविवार का दूसरा नाम ..... है।

(ख) गणतंत्र दिवस ..... को मनाया जाता है।

..... है।

(घ) 'श' से शुरू होने वाले दिन ..... और ..... हैं।

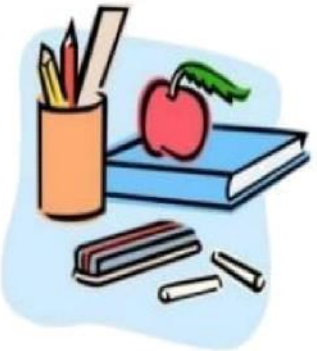

(ड़) किसमस ..... को मनाया जाता है।

(च) मेरा जन्मदिवस ..... के महीने में आता है।

बताओ तो जानें –

(क) सप्ताह के आखिरी दिन का नाम – .....

.....

(ग) साल के पहले महीने का नाम – .....

(घ) गाँधी जयंती किस महीने में मनाई जाती है ? – .....

(ड़) साल के आखिरी महीने का नाम – .....

(च) 'इतवार' का दूसरा नाम – .....

CLASS-III

SUBJECT:

MATHEMATICS

WORKSHEET- 1

1. Circle the largest number-

a) 526	517	562	518
b) 679	697	687	678
c) 3298	3169	3578	3346
d) 8123	8569	8268	8939

2. Write the place value and face value of each digit in the following numbers -

a) 5467
b) 2583
c) 3729
d) 5094

3. Put the correct sign >, < or =.

a. 3,678 ☐ 5,869

b. 1,359 ☐ 1,245

c. 6,891 ☐ 9,895

d. 2,013 ☐ 3,102

4. Write each of the following in the expanded form.

a) 765I = _____
b) 8093 = _____
c) 8666 = _____

5. What comes before and after to the given numbers?

S.NO	BEFORE	NUMBERS	AFTER
a		789	
b		5299	
c		599	

6. Write the name of each of the following numbers

a) 525

b) 320

c) 927

7. Complete the series:

a)

2001	2002			2005
2006		2008		
2011			2014	

b)

8601		**8603**		**8605**
	8607		8609	
8611			8614	
	8617			8620

8. Write the short form of the following----

a) 900 + 30 + 2 = _____

b) 700 + 2 = _____

c) 100 + 20 + 3 = _____

9. Circle the smallest number.

a) 412, 455, 318, 680

b) 213, 549, 414, 893

c) 766, 805, 795, 545

10. Write the numeral for each of the following ----

a) Seven thousand eight hundred and ninety-two _____

b) Five thousand six hundred and twenty-one _____

c) Nine thousand nine hundred and ninety-nine _____

d) Six thousand and six hundred _____

CLASS-III

SUBJECT:

Science

WORKSHEET-

1

1. Write any four ill effects of eating junk food.

1._____

2._____

3._____

4._____

State whether the following statements are true or false-

a. Garbage attracts disease causing germs._____

b. A clean house is not very important for our health._____

c. Pesticides are harmful chemicals._____

d. Big cities have multi-storeyed buildings and houses._____

e. Microwave cooking is an oldest method of cooking._____

Choose the correct option-

a _____ are mostly found in villages.

. Kutcha

. Pucca

b. We must spray our house with _____.

.Pesticides

.Water spray

c. We must keep our house neat and_____ _.

.dirty

.clean

d. To stay healthy ,We must drink plenty of _____.

.water

.cola

S.St

1. Which kind of garbage can be disposed off in the following containers-

a. Biodegradable waste (Green) _____

b. Non-biodegradable waste (blue)

_____

c. Hazardous waste (Red)

_____

2. Make a list of healthy five items that you consume without any skip.

3.

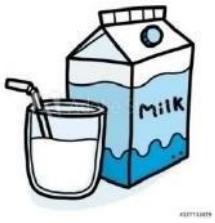

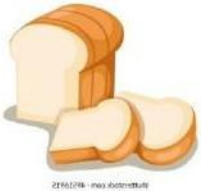

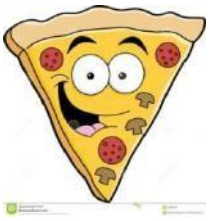

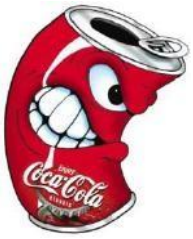

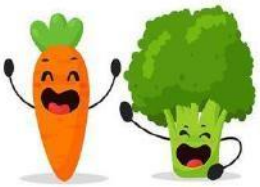

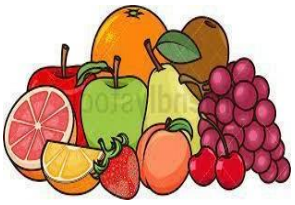

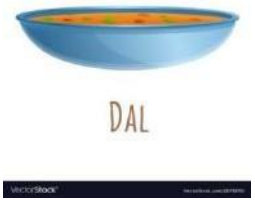

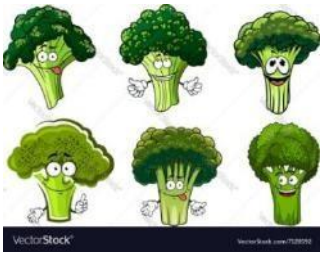

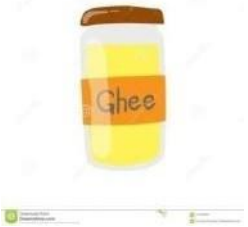

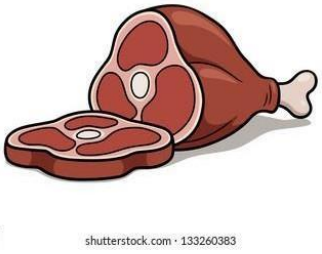

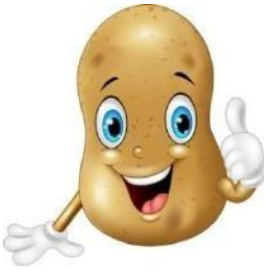

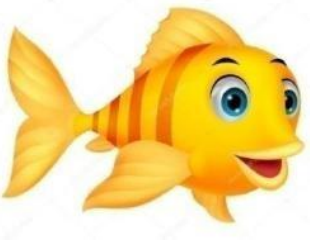

Classify among the pictures-Energy giving food, Body-building food, Protective food items-

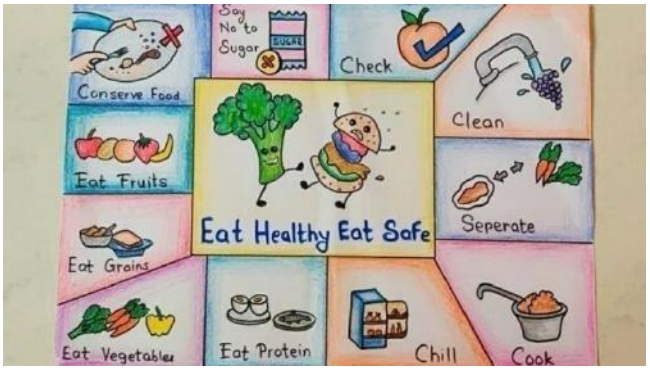

ACTIVITY-1

HEALTHY FOOD FOR HEALTHY LIFE

A healthy diet is essential for good health and nutrition. It protects you against many diseases. Eating a variety of food is essential for healthy diet. Prepare a poster of healthy food and give slogan 'THINK HEALTHY FIRST' and make people aware with a need to eat healthy food for better lifestyle. Here is a hint to make a poster.

CLASS-III
SUBJECT:
COMPUTER
Topic: Computer Hardware & Software

Q1. Fill in the blanks: -

1. A_____is an electronic machine that takes instructions from us and gives the result after processing.
2. All the physical parts that can be touched and are attached to the computer are called _____.
3. Set of instructions that tell the computer how to do a particular task are called _____.
4. The hardware components that allow you to enter data and instructions into a computer is called an _____device.
5. The hardware component that shows you the final result is called an_____device.
6. Input device with many small buttons to enter data into the computer is called a _____.
7. Input device that fits under the palm of your hand is_____.
8. The main storage device that a computer uses to store information is the _____.
9. A printer gives us a_____copy in the computer.
10. _____is called the brain of the computer.

Q2. Name two types of Computer :

a._____b. _____

Q3.Name any two:

(a)Hardware:_____

(b)Software:_____

Q4.A computer works on the following

principle: INPUT>_____>OUTPUT

Important Pointers for Holiday homework

- Holiday Homework needs to be done in neat handwriting.
- Activities should be presented beautifully with excellent creativity.
- Holiday Homework is mandatory to be done by all the students within the stipulated time.
- Students who won't be able to take out the print out of the Holiday Homework can do it in the notebook only by mentioning the question no. and writing the answers.
- Holiday Homework will be evaluated in overall result.

HAPPY HOLIDAYS!!!